Block Twins

by Serhiy and Peter Grabarchuk

Puzzles.COM

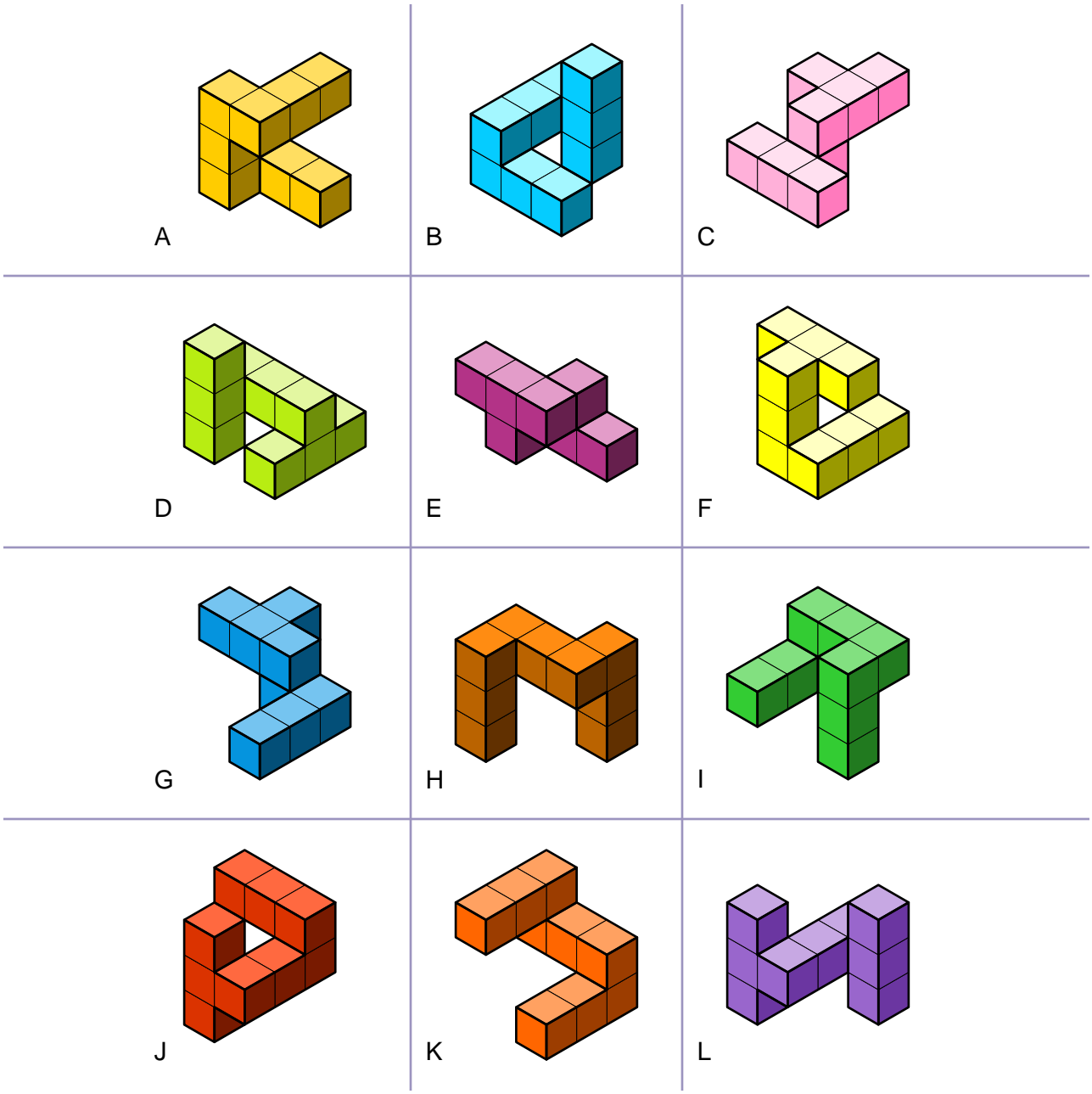

There are six pairs of identical shapes in this diagram. Can you find each of them? A shape from one pair doesn't appear in another.

More from the authors at GrabarchukPuzzles.com

Posted: August 2, 2009

Puzzle concept: Copyright © 2009 Serhiy and Peter Grabarchuk.
Web page: Copyright © 2009 ThinkFun Inc. All Rights Reserved.
Permission is granted for personal use only.
This puzzle may not be duplicated for personal profit.

ThinkFun® Everybody Plays®

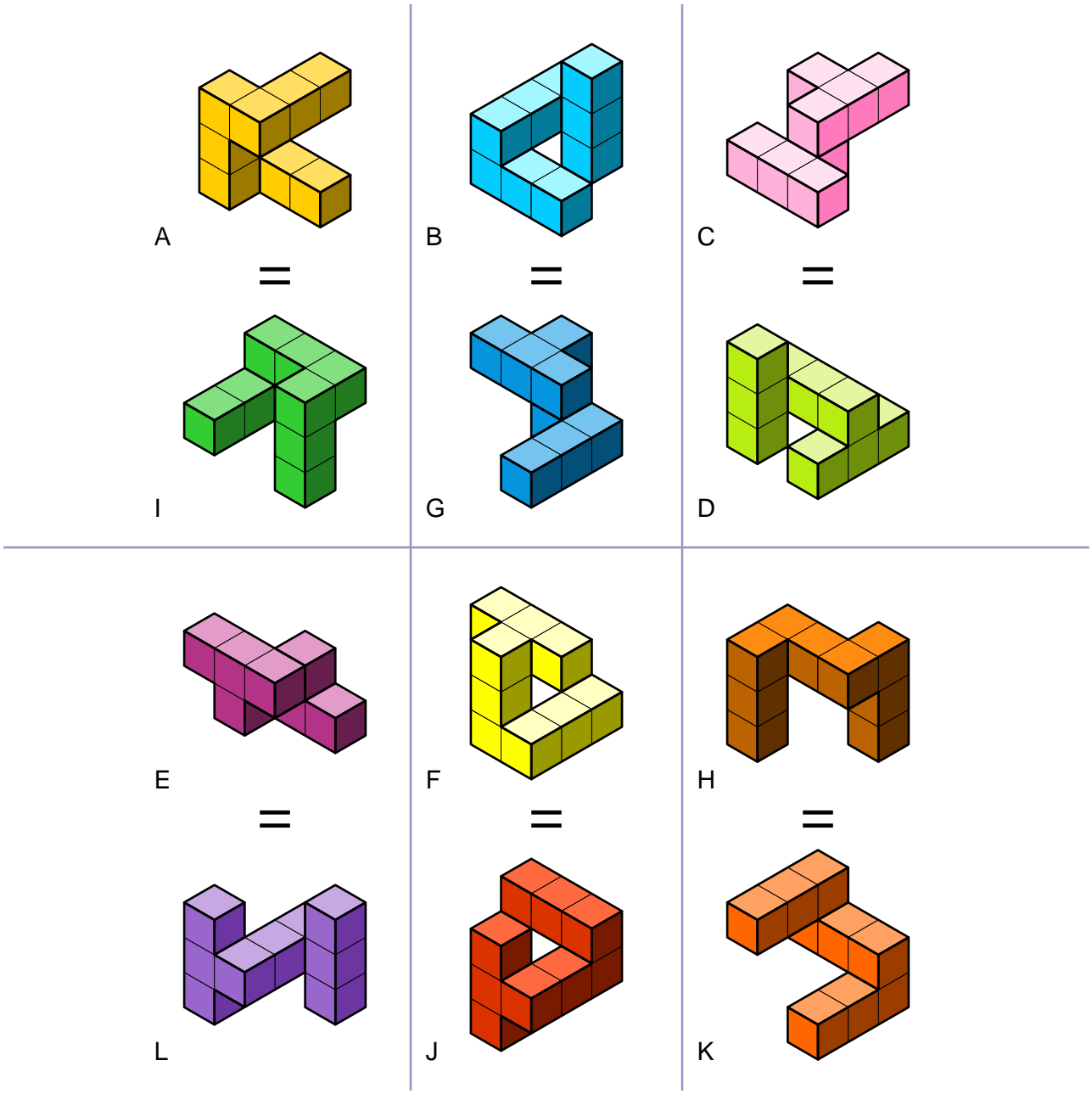

The solution is presented in the diagram.

Puzzle concept: Copyright © 2009 Serhiy and Peter Grabarchuk.
Web page: Copyright © 2009 ThinkFun Inc. All Rights Reserved.
Permission is granted for personal use only.
This puzzle may not be duplicated for personal profit.
ThinkFun® Everybody Plays®