Counting the Triangles 2

Puzzles.COM

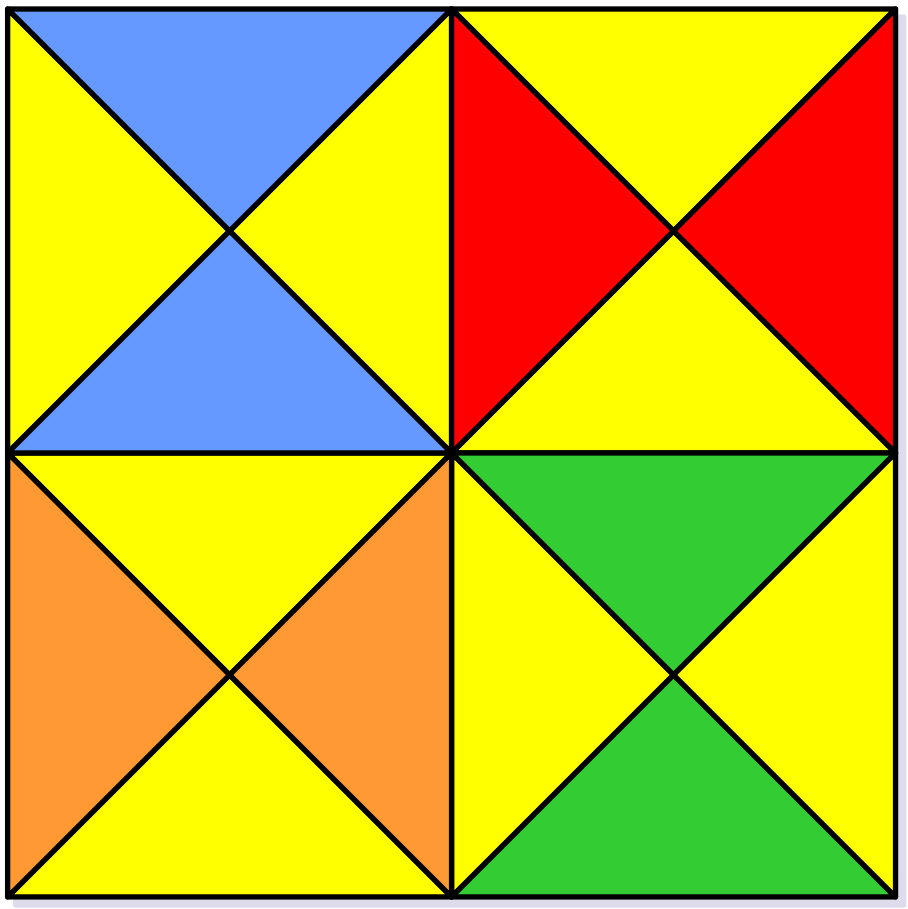

How many triangles (counting ones of all possible sizes) can you find in the illustration?

Copyright © 2007 ThinkFun Inc. All Rights Reserved.
Permission is granted for personal use only.
This puzzle may not be duplicated for personal profit.

ThinkFun® Everybody Plays®

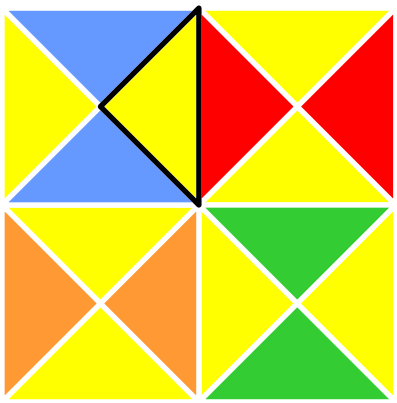

x16

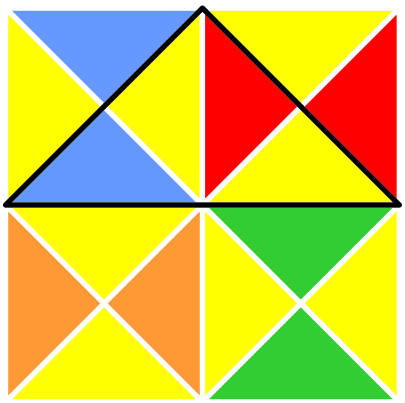

x8

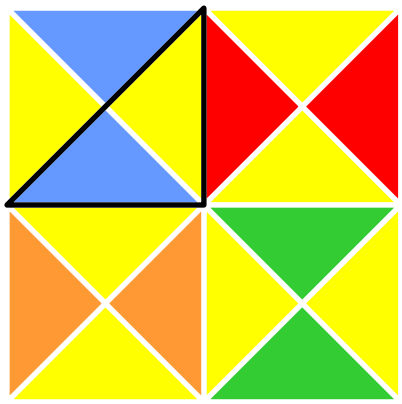

x16

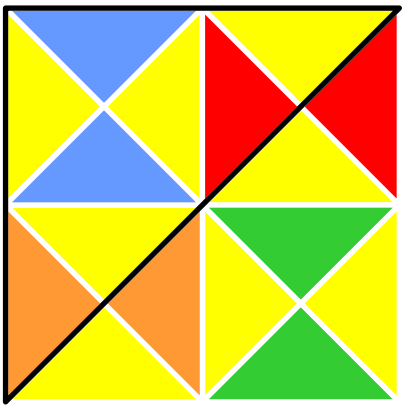

x4

There are 44 triangles of all possible sizes in this figure. The exact numbers of the triangles of every size and shape are shown in the respective diagrams in the illustration.

Copyright © 2007 ThinkFun Inc. All Rights Reserved.
Permission is granted for personal use only.
This puzzle may not be duplicated for personal profit.
ThinkFun® Everybody Plays®